Name: _____
Date: _____

Milking Cow Inequalities

Complete the inequality with a >, <, or =.

1.

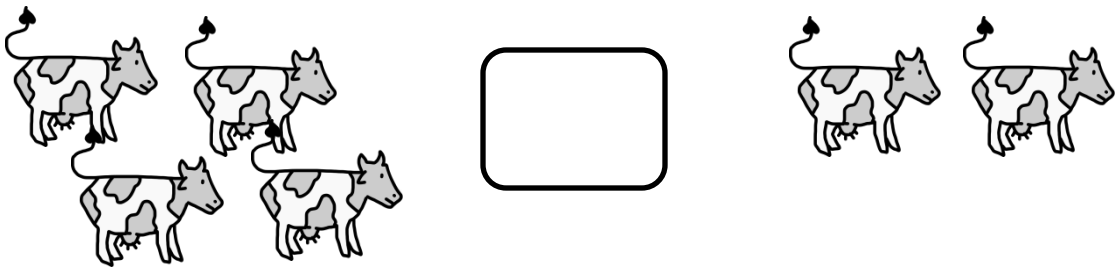

2.

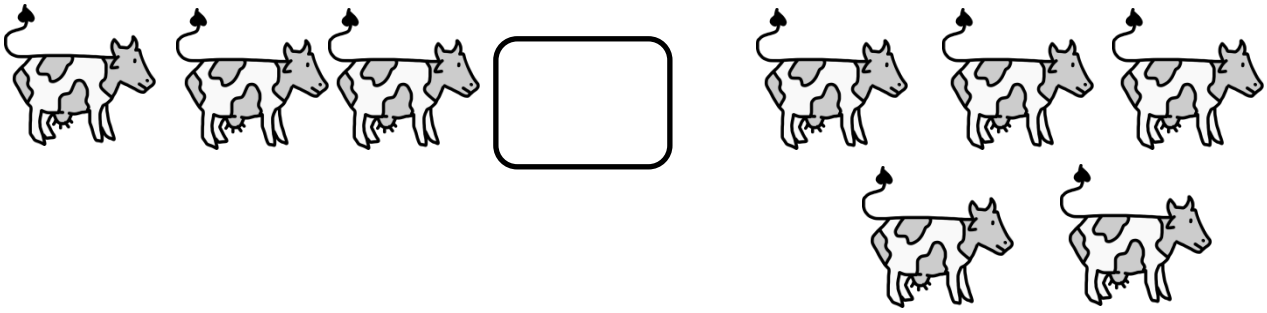

3.

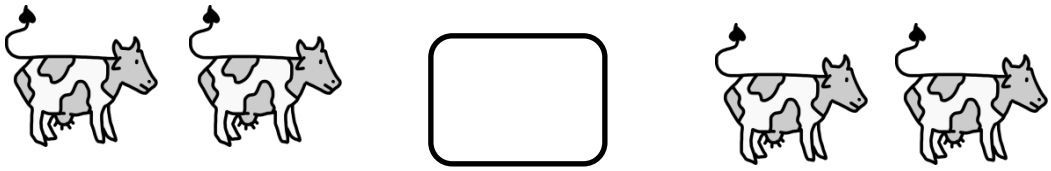

Name: _____
Date: _____

Answer Key

1. >

2. <

3. =