Name:_____
Date: _____

Taking Apples Away

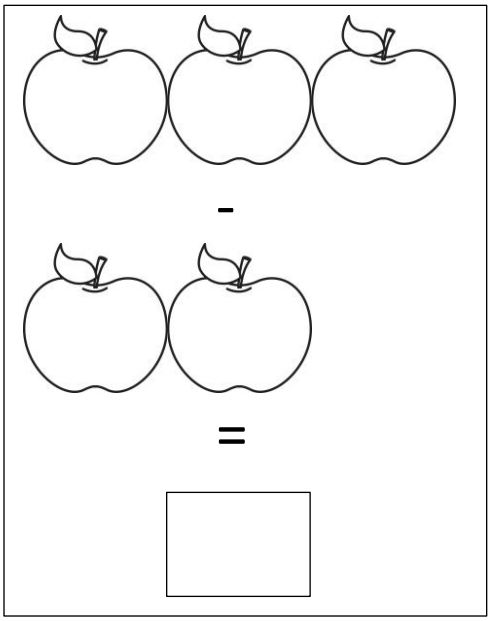

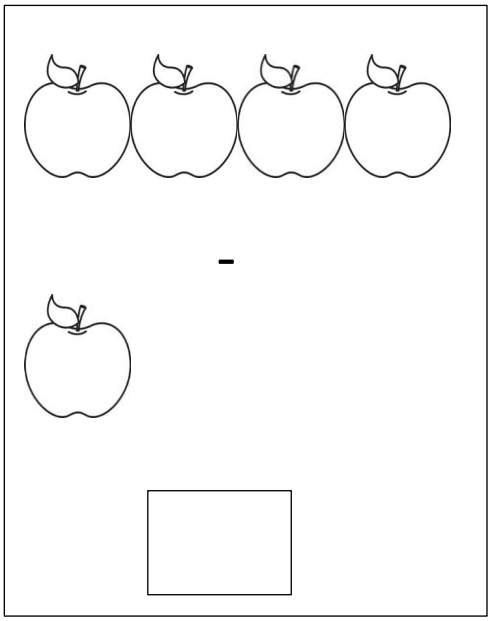

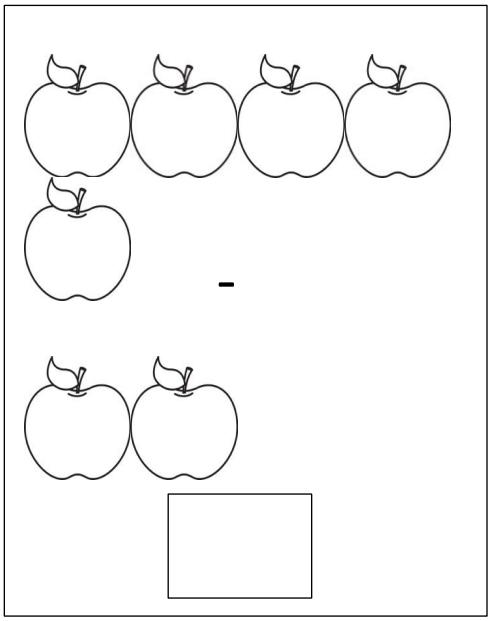

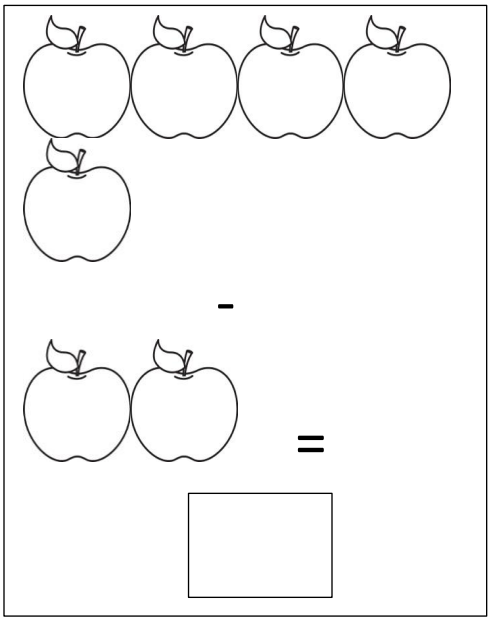

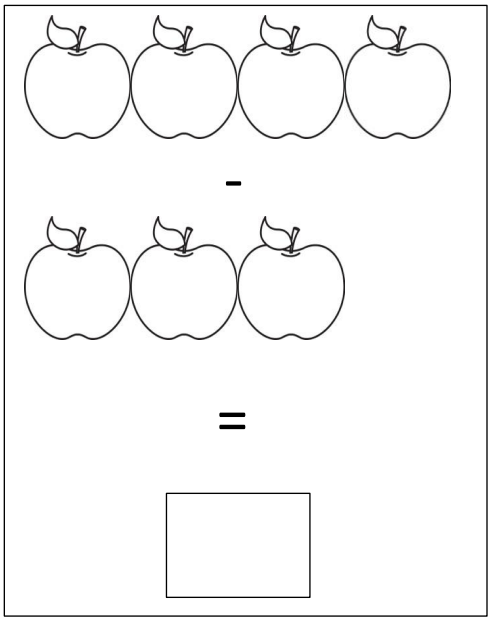

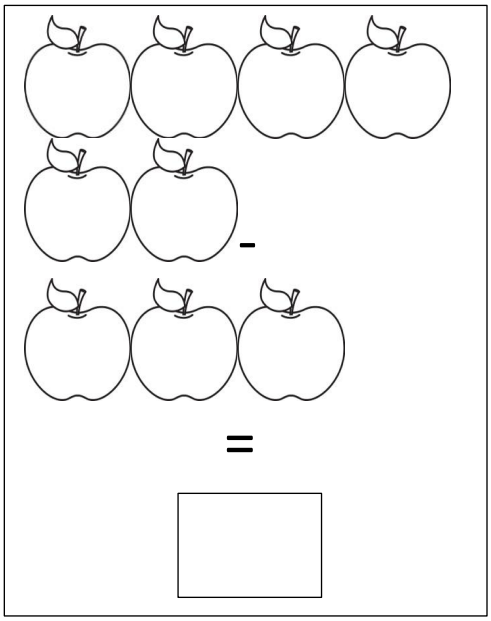

Subtract the following math problems below. Put the difference in the box.