Name:_____
Date: _____

Multiplying Apples

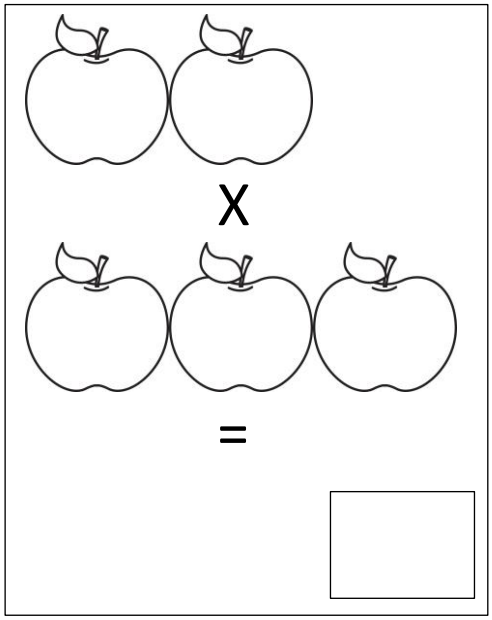

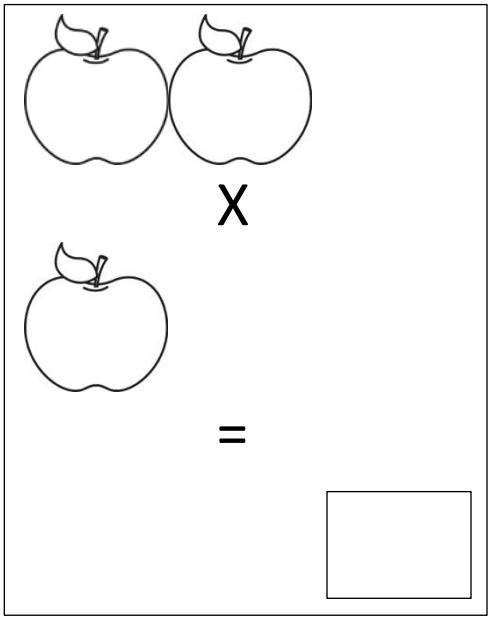

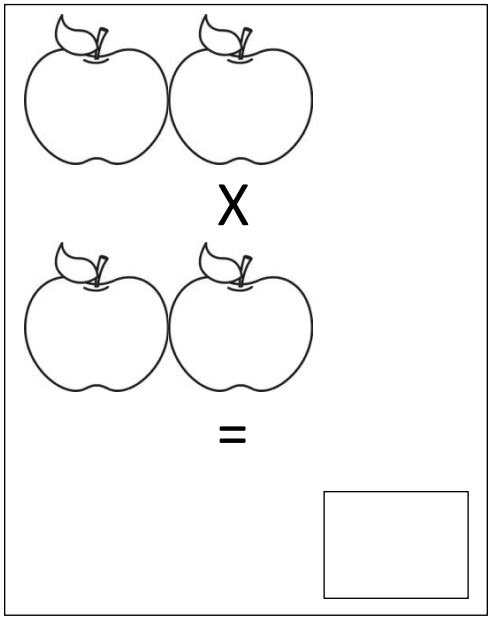

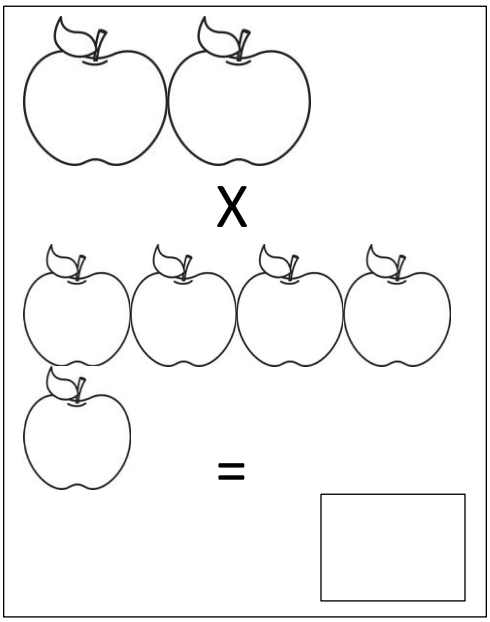

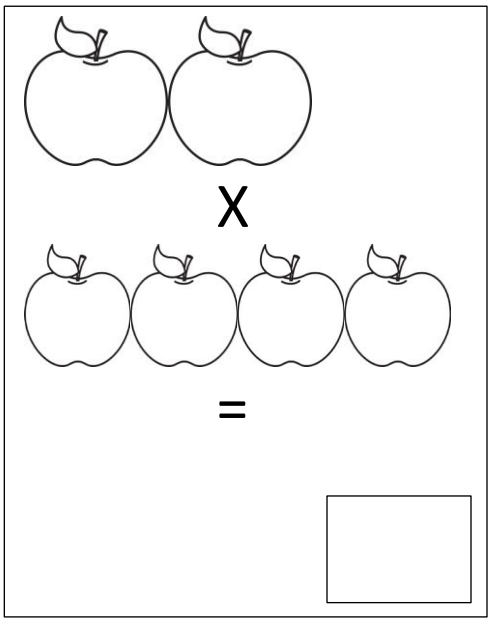

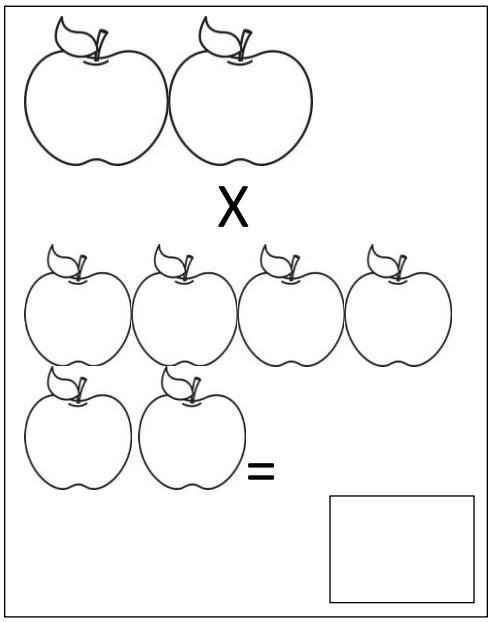

Multiply the following math problems below. Be sure to put the product in the box.